Temperate and subtropical zones
Farming in Italy – wine, olives and sheep

1 In northern Italy the climate is very different to the south.

a)

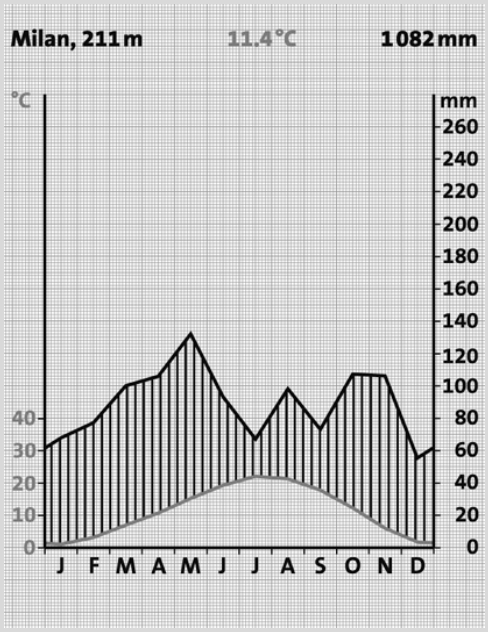

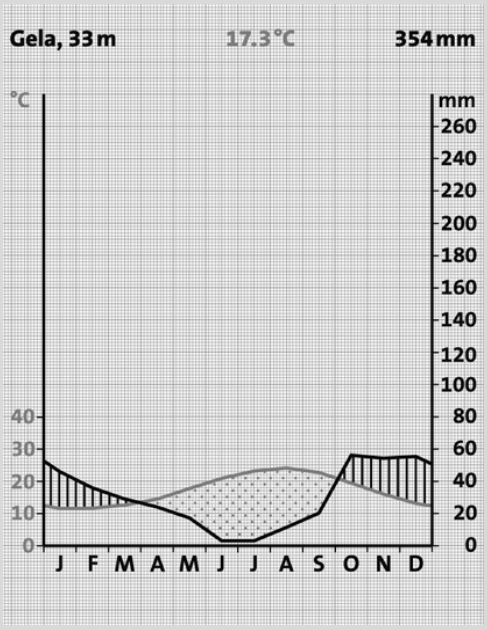

Compare the two climate graphs. Talk to a partner and say what is the same and what is different.

	Milan	Gela
Temperature		
Precipitation		
Height above sea level		
Climate zone (Köppen – Geiger) (altlas)		

b) Guess which place is better for farming and why?

I think _____ is better for farming because _____

_____

_____

_____

_____

name: **class:** **date:**

© Ernst Klett Verlag GmbH, Stuttgart 2010. | www.klett.de | Erstellt für: TERRA Geography | ISBN: 978-3-12-104510
Alle Rechte vorbehalten. Von dieser Druckvorlage ist die Vervielfältigung für den eigenen Unterrichtsgebrauch gestattet.
Die Kopiergebühren sind abgegolten. Für Veränderungen durch Dritte übernimmt der Verlag keine Verantwortung.

Temperate and subtropical zones
Farming in Italy – wine, olives and sheep

2 It is true that Italy has not the best conditions for agriculture because there are many mountains. However, there are some areas where people can farm.

a) Use a thematic map in your atlas and find out what is cultivated in Italy. Draw pictures and write down the correct English word.

Example: olives			
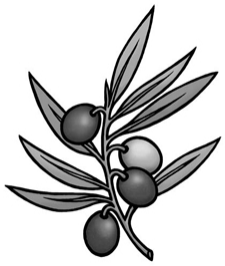			

b)

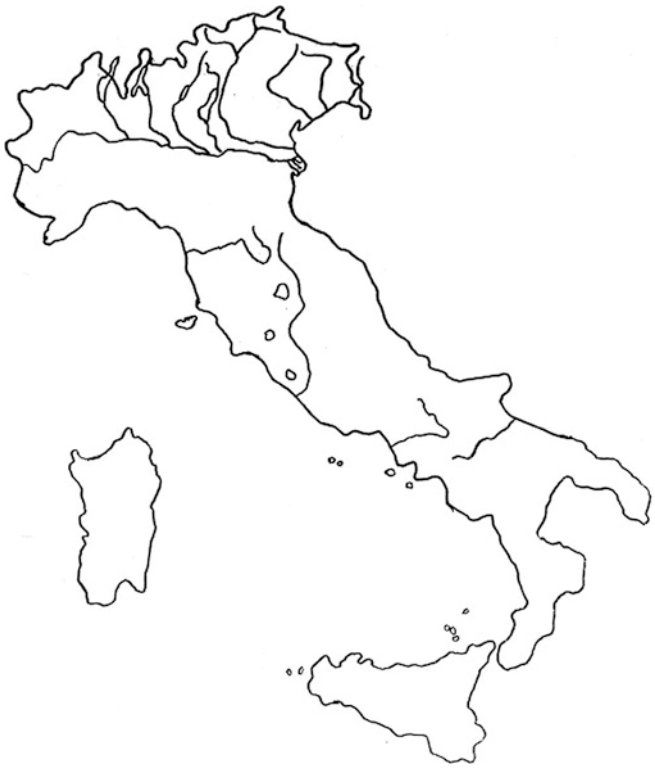

Find out where these things are cultivated (atlas). Draw it in the map. Don't forget a key for your map.

name: **class:** **date:**

Klett

© Ernst Klett Verlag GmbH, Stuttgart 2010. | www.klett.de | Erstellt für: TERRA Geography | ISBN: 978-3-12-104510
Alle Rechte vorbehalten. Von dieser Druckvorlage ist die Vervielfältigung für den eigenen Unterrichtsgebrauch gestattet.
Die Kopiergebühren sind abgegolten. Für Veränderungen durch Dritte übernimmt der Verlag keine Verantwortung.

3

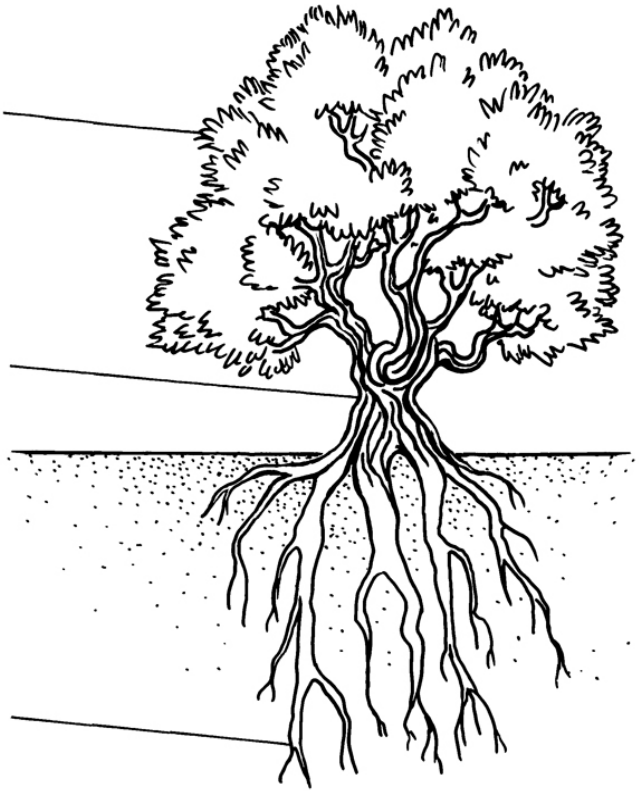

The olive tree has adapted to the Mediterranean climate. Write down a short phrase to say how the olive tree has adapted (1–3) to the climate.

Useful words:
condition – Bedingung, to cultivate – anbauen, to adapt – anpassen

name: **class:** **date:**

© Ernst Klett Verlag GmbH, Stuttgart 2010. | www.klett.de | Erstellt für: TERRA Geography | ISBN: 978-3-12-104510
Alle Rechte vorbehalten. Von dieser Druckvorlage ist die Vervielfältigung für den eigenen Unterrichtsgebrauch gestattet.
Die Kopiergebühren sind abgegolten. Für Veränderungen durch Dritte übernimmt der Verlag keine Verantwortung.